TW 11+ Free Resources: Pack 1

This set contains:

- Mini English Paper
- Mini Maths Paper
- Mini Verbal Reasoning Paper
- Answer Sheets
- Answer Key

Instructions:

- Find a quiet place to sit.
- Use the multiple choice answer sheet to mark your answers by drawing a thin horizontal line in the box corresponding to the answer of your choice ( ).
- Practice under timed conditions.

Review:

Once you have marked the test, you can identify the student's strengths and weaknesses. Work in constructive ways to build the student's confidence. Be encouraging and stay positive.

At Tutor World we offer high-quality tuition and premium 11+ resources to help you on your 11+ journey to success.

To find out more, get in touch via the following:
info@tutorworlduk.com | **07588 359280**

You can also visit our website at www.tutorworlduk.com for more resources.

All rights reserved, including translation. No part of this publication may be reproduced, or transmitted, in any form or by any means, electronic or mechanical, including photocopying, recording or duplication in any information storage and retrieval system, without permission in writing from TUTOR WORLD EDUCATION LTD. This product is licensed for single use by the purchaser only.

SECTION 1: SPELLING EXERCISE

In this exercise there are some **spelling** mistakes. On each numbered line there is either **one** mistake or **no** mistake. Find the group of words with the mistake in it and mark its letter on your answer sheet. **If there is no mistake, mark N.**

1 In the absense of his usual teacher, the childish boy was loud and distracting.

A B C D

2 The business was thriving, and custemers flocked to the shop in their hundreds.

A B C D

3 Although she apologised for stepping on his foot, the man thought it was diliberate.

A B C D

4 The sound of bass from the neighbour's speaker was vibrating the walls intentsly.

A B C D

5 Parvati's new pony was just as majestic as she had always imagined it would be.

A B C D

All rights reserved, including translation. No part of this publication may be reproduced, or transmitted, in any form or by any means, electronic or mechanical, including photocopying, recording or duplication in any information storage and retrieval system, without permission in writing from TUTOR WORLD EDUCATION LTD. This product is licensed for single use by the purchaser only.

SECTION 2: SENTENCE COMPLETION EXERCISE

In this exercise, you have to choose the **best** word, or **group of words,** to complete the sentences so that they make sense and are written in correct English. You should choose one of the five answers and **mark its letter on your answer sheet.**

6 Neil hadn't **thunk** (A) **thinked** (B) **thought** (C) **though** (D) **tough** (E) about where he was going to put the new sofa before he bought it.

7 Next week they want to paint **they're** (A) **their** (B) **there** (C) **they'll** (D) **they** (E) garden shed blue!

8 Tom **should of** (A) **would of** (B) **could of** (C) **should have** (D) **could have** (E) started the homework by now, but he was too busy gaming.

9 It was the most beautiful **site** (A) **side** (B) **sight** (C) **sighed** (D) **syte** (E) for a picnic in all of the country.

10 Nadia **hurried** (A) **hurryed** (B) **hurrying** (C) **hurry** (D) **hurryied** (E) to catch the last train before midnight.

END OF ENGLISH SECTION

All rights reserved, including translation. No part of this publication may be reproduced, or transmitted, in any form or by any means, electronic or mechanical, including photocopying, recording or duplication in any information storage and retrieval system, without permission in writing from TUTOR WORLD EDUCATION LTD. This product is licensed for single use by the purchaser only.

1 There are 183 books on a bookcase.
On two more bookcases, there are 239 and 166 books.
How many books are there altogether on the bookcases?

A 589 B 479 C 678 D 578 E 588

2 Look at the sequence of numbers below.
1.5 5 8.5 12 ...
What is the next number in the sequence?

A 3.5 B 15 C 15.5 D 1.5 E 16.5

3 Mrs. Cusack buys 5 packs of rolls for a picnic.
Each pack contains 6 rolls.
She makes 2 rolls for each person at the picnic.
There are 13 people at the picnic.
How many rolls will be left over?

A 4 B 30 C 17 D 26 E 2

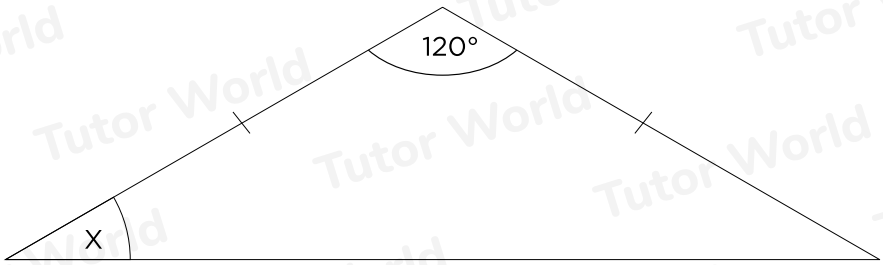

4 Look at the triangle below.

What is the size of the angle labelled X?

A 80° B 60° C 30° D 50° E 40°

5 **16 + 5 x 8 – (3 + 2 x 3) =**

A 153 B 159 C 41 D 49 E 47

All rights reserved, including translation. No part of this publication may be reproduced, or transmitted, in any form or by any means, electronic or mechanical, including photocopying, recording or duplication in any information storage and retrieval system, without permission in writing from TUTOR WORLD EDUCATION LTD. This product is licensed for single use by the purchaser only.

6 A bag of flour weighs 800g.
A bigger bag weighs 30% more.
How much does the bigger bag of flour weigh?

A 1.24kg B 1.04kg C 2.40kg D 1.80kg E 0.83kg

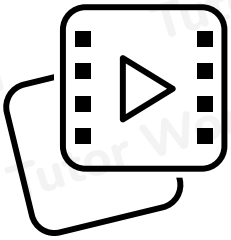

7 The board below shows the price of tickets for a cinema.

Ticket Prices

Adult: £6.50
Child: £4.50
Deluxe: £10.00

Jessica buys two adult tickets and a child ticket.
She pays with a £20 note.
How much change does Jessica receive?

A £3.00 B £4.50 C £7.50 D £2.50 E £1.50

8 Kyle goes to the high street at 10:40am and starts shopping.
After a while, he buys a drink and sits down for 25 minutes.
Then, he does more shopping and leaves the high street at 1:15pm.
How much time did Kyle spend shopping?

A 1hr 30mins B 2hrs 10mins C 1hr 50mins D 1hr 55mins E 2hrs 35mins

9 A rectangle has a perimeter of 32cm.
The short sides are 4cm each.
What is the area of this rectangle?

A $48cm^2$ B $24cm^2$ C $12cm^2$ D $56cm^2$ E $64cm^2$

All rights reserved, including translation. No part of this publication may be reproduced, or transmitted, in any form or by any means, electronic or mechanical, including photocopying, recording or duplication in any information storage and retrieval system, without permission in writing from TUTOR WORLD EDUCATION LTD. This product is licensed for single use by the purchaser only.

10

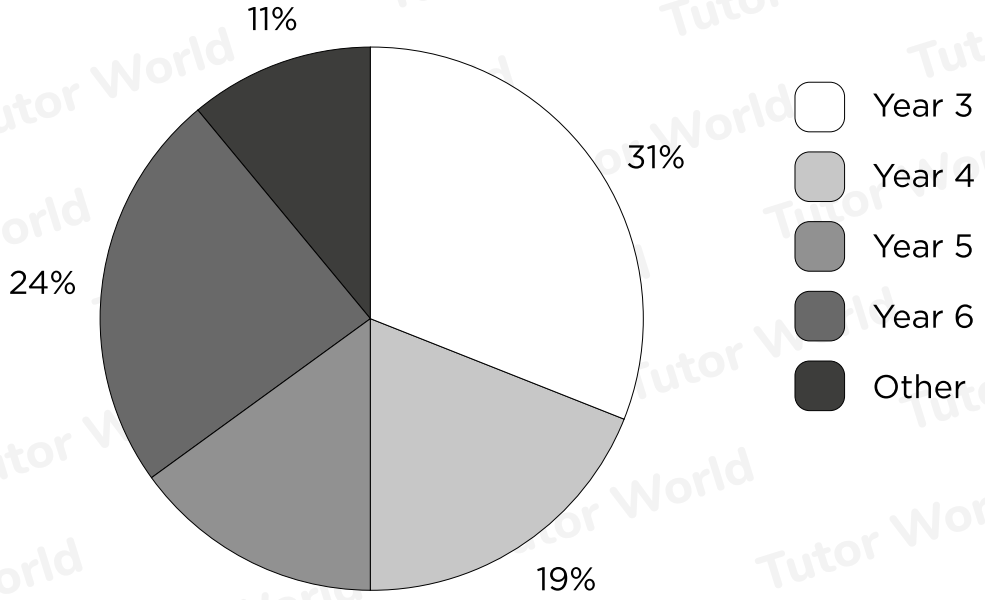

700 children take part in a survey.
The pie chart shows what year group the children are in.

How many children in the survey are in year 3?

A 310 B 217 C 93 D 360 E 70

END OF MATHS SECTION

All rights reserved, including translation. No part of this publication may be reproduced, or transmitted, in any form or by any means, electronic or mechanical, including photocopying, recording or duplication in any information storage and retrieval system, without permission in writing from TUTOR WORLD EDUCATION LTD. This product is licensed for single use by the purchaser only.

SECTION 1: COMPOUND WORDS

In these questions, find the **two** words, **one** from each group, that together make **one** correctly-spelt word, without changing the order of the letters. The word from the first group always comes first. Mark **both** words on the answer sheet.

1

(run go ring)

A run
B go
C ring

(fast far way)

X fast
Y far
Z way

2

(tin son con)

A tin
B son
C con

(oil test set)

X oil
Y test
Z set

3

(time hop dug)

A time
B hop
C dug

(clock less men)

X clock
Y less
Z men

4

(bin pig hunt)

A bin
B pig
C hunt

(let mint trip)

X let
Y mint
Z trip

5

(old time car)

A old
B time
C car

(door book rot)

X door
Y book
Z rot

All rights reserved, including translation. No part of this publication may be reproduced, or transmitted, in any form or by any means, electronic or mechanical, including photocopying, recording or duplication in any information storage and retrieval system, without permission in writing from TUTOR WORLD EDUCATION LTD. This product is licensed for single use by the purchaser only.

SECTION 2: COMPLETE THE WORD

In these questions, you must pick the three-letter word which completes the word in capitals so that the sentence makes sense. The three-letter word can go anywhere between the capital letters but the order of the letters must **not** be changed. Mark the correct answer on your answer sheet.

6 The chef chopped onions, potatoes and **CABE** for the soup.

A BID B LIT C LIE D BAG E BIG

7 He was **CONFD** by the contradictory instructions.

A USE B ALL C OIL D INN E END

8 Having climbed carefully up the **DER**, I could reach the window.

A LAW B LID C LIT D ADD E LAD

9 The computer whiz **PROGMED** the application perfectly.

A RAT B RUM C ROM D APP E RAM

10 My sister is rather **SBORN** sometimes.

A NOD B TUB C PIT D EAR E INN

END OF VERBAL SECTION

All rights reserved, including translation. No part of this publication may be reproduced, or transmitted, in any form or by any means, electronic or mechanical, including photocopying, recording or duplication in any information storage and retrieval system, without permission in writing from TUTOR WORLD EDUCATION LTD. This product is licensed for single use by the purchaser only.

Answer Sheet

Pupil's Name
School Name

DATE OF TEST		
Day	Month	Year

UNIQUE PUPIL NUMBER

SCHOOL NUMBER

DATE OF BIRTH		
Day	Month	Year

Mark your answers with a line like this

ENGLISH PAPER

1	2	3	4	5
A	A	A	A	A
B	B	B	B	B
C	C	C	C	C
D	D	D	D	D
N	N	N	N	N

6	7	8	9	10
A	A	A	A	A
B	B	B	B	B
C	C	C	C	C
D	D	D	D	D
E	E	E	E	E

MATHS PAPER

1	2	3	4	5
589	3.5	4	80°	153
479	15	30	60°	159
678	15.5	17	30°	41
578	1.5	26	50°	49
588	16.5	2	40°	47

6	7	8	9	10
1.24kg	£3.00	1hr 30mins	48cm²	310
1.04kg	£4.50	2hrs10 mins	24cm²	217
2.40kg	£7.50	1hr 50mins	12cm²	93
1.80kg	£2.50	1hr55mins	56cm²	360
0.83kg	£1.50	2hrs35mins	64cm²	70

VERBAL REASONING PAPER

1	2	3	4	5
run / fast	tin / oil	time / clock	bin / let	old / door
go / far	son / test	hop / less	pig / mint	time / book
ring / way	con / set	dug / men	hunt / trip	car / rot

6	7	8	9	10
A	A	A	A	A
B	B	B	B	B
C	C	C	C	C
D	D	D	D	D
E	E	E	E	E

END OF TEST

© TUTOR WORLD EDUCATION LTD, 2021

ANSWER KEY

ENGLISH	
1	A
2	B
3	D
4	D
5	N
6	C
7	B
8	D
9	A
10	A

MATHS	
1	E
2	C
3	A
4	C
5	E
6	B
7	D
8	B
9	A
10	B

VERBAL	
1	AZ
2	CY
3	AY
4	BX
5	CZ
6	D
7	A
8	E
9	E
10	B

© TUTOR WORLD EDUCATION LTD, 2021